# Grandparents/Older Person Interview Questions

1. Name:
2. When and where were you born?
3. What were your parent's names?
4. What is your best memory of your mum and dad?
5. Where did you grow up?
6. How many people are in your family?
7. What was family life like when you were growing up?
8. What did you used to do for fun?
9. What was your house like growing up?

10. What jobs or chores did you do growing up?

11. Did you like school?

12. What did you want to be when you grew up?

13. How did you meet

Grandma/Grandpa/husband/wife?

14. What jobs have you had?

15. What would be your recipe for happiness?

16.

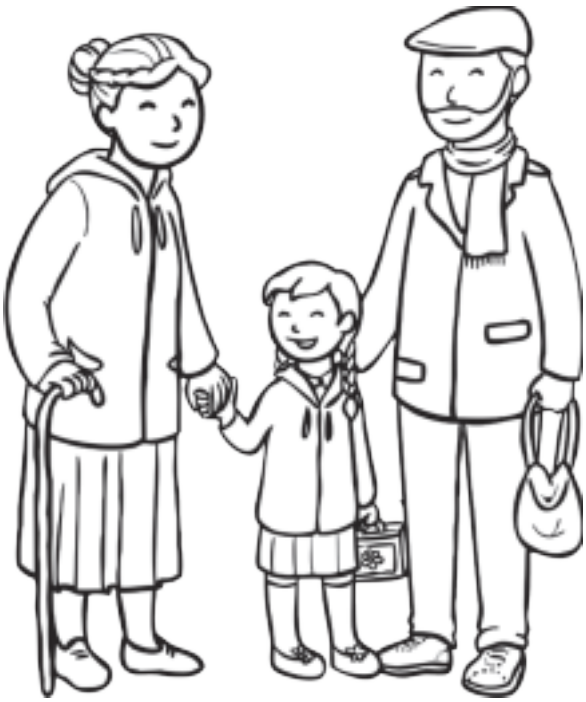

What is your proudest achievement?

# T3 Week 8 Spelling Sheet **'ou'**

| Words | Monday | Tuesday | Wednesday | Thursday |
|---|---|---|---|---|
| cloud | | | | |
| house | | | | |
| round | | | | |
| mouth | | | | |
| outside | | | | |
| proud | | | | |

# T3 Week 8 Spelling Sheet **'ou'**

| Words | Monday | Tuesday | Wednesday | Thursday |
|---|---|---|---|---|
| sour | | | | |
| amount | | | | |
| around | | | | |
| ground | | | | |
| mountain | | | | |
| profound | | | | |

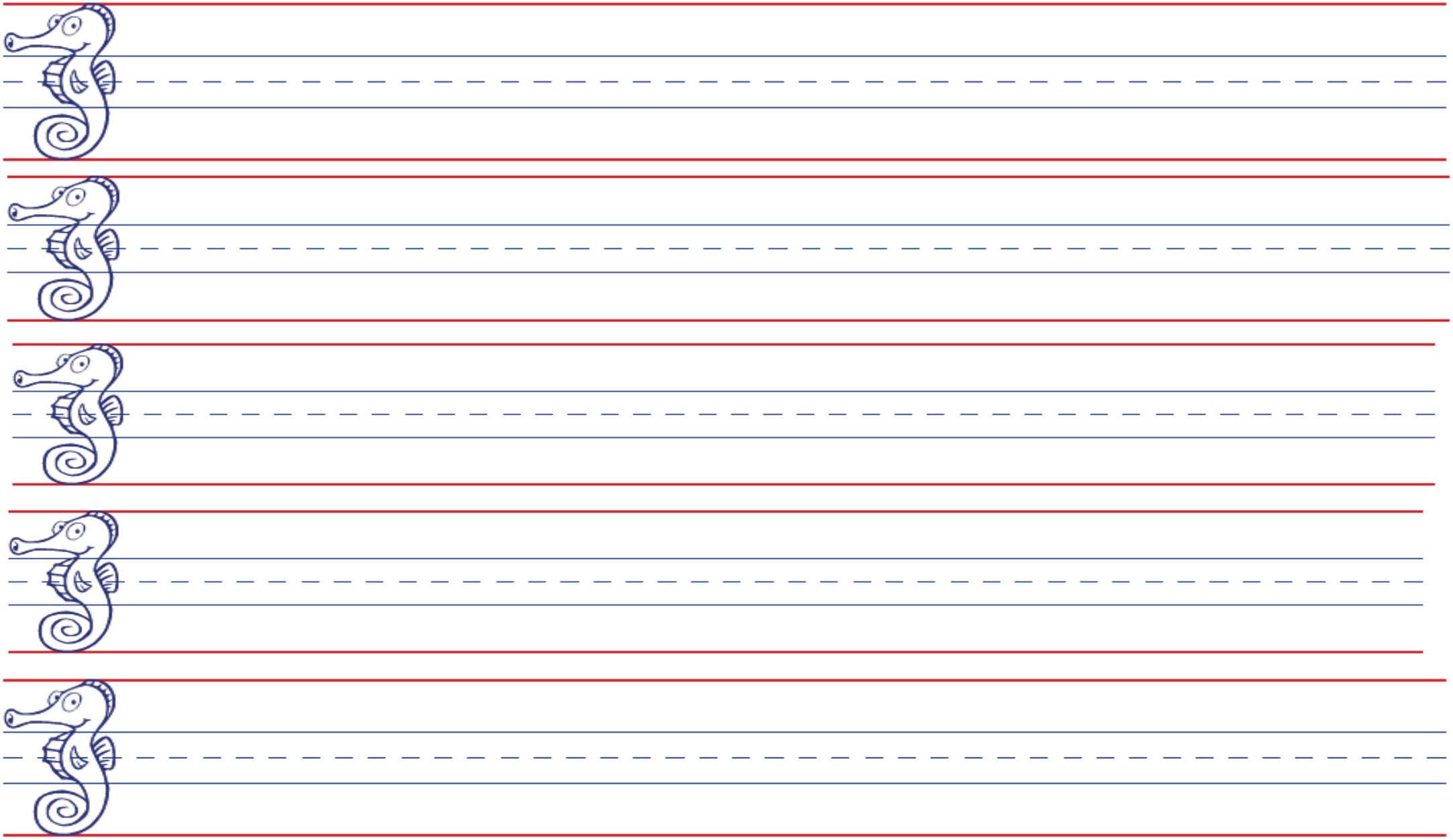

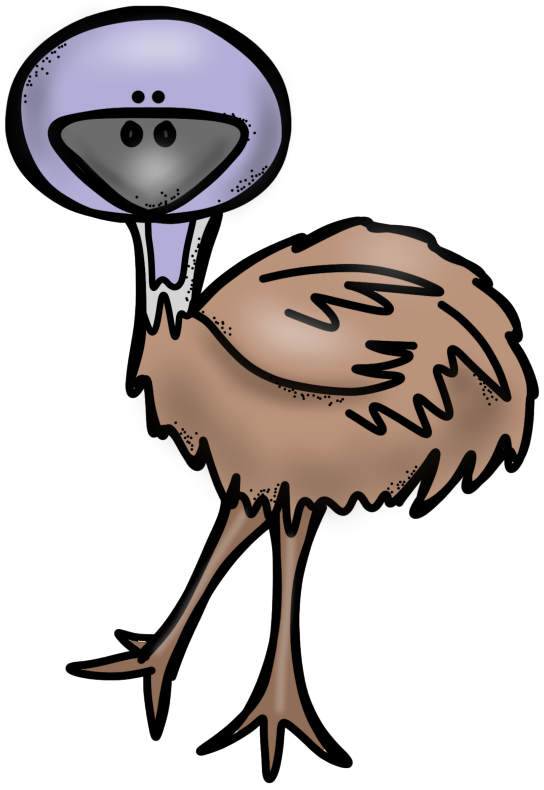

# Emus

The emu is Australia's largest **bird** with adults standing at around 2m tall. They have long necks and extra long legs to enable them to run at speeds of up to 50km per hour. Although emus are covered with fluffy feathers, they are unable to fly as their wings are too small.

Emus are **omnivores** and eat both plants and meat. They like to eat grass, insects, flowers and fruits.

Emus can be found in some woodlands and grasslands across all states of Australia except Tasmania.

Once a female emu lays its eggs, the male emu will look after them for the entire incubation period of around 60 days. During this time, the male emu will rarely eat or leave the nest. 7 days after hatching, emu **chicks** are able to leave the nest and feed themselves. The father will look after the chicks for the next 2 years.

©2015 Miss Jacobs' Little Learners

Name: _____ Date: _____

# My Information Report on emus

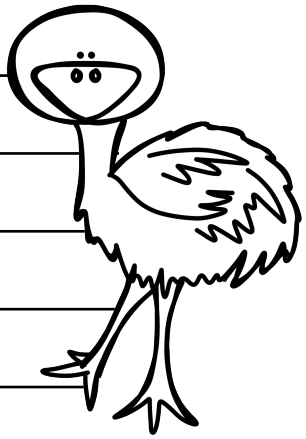

Copyright © 2020 Teaching In Colour

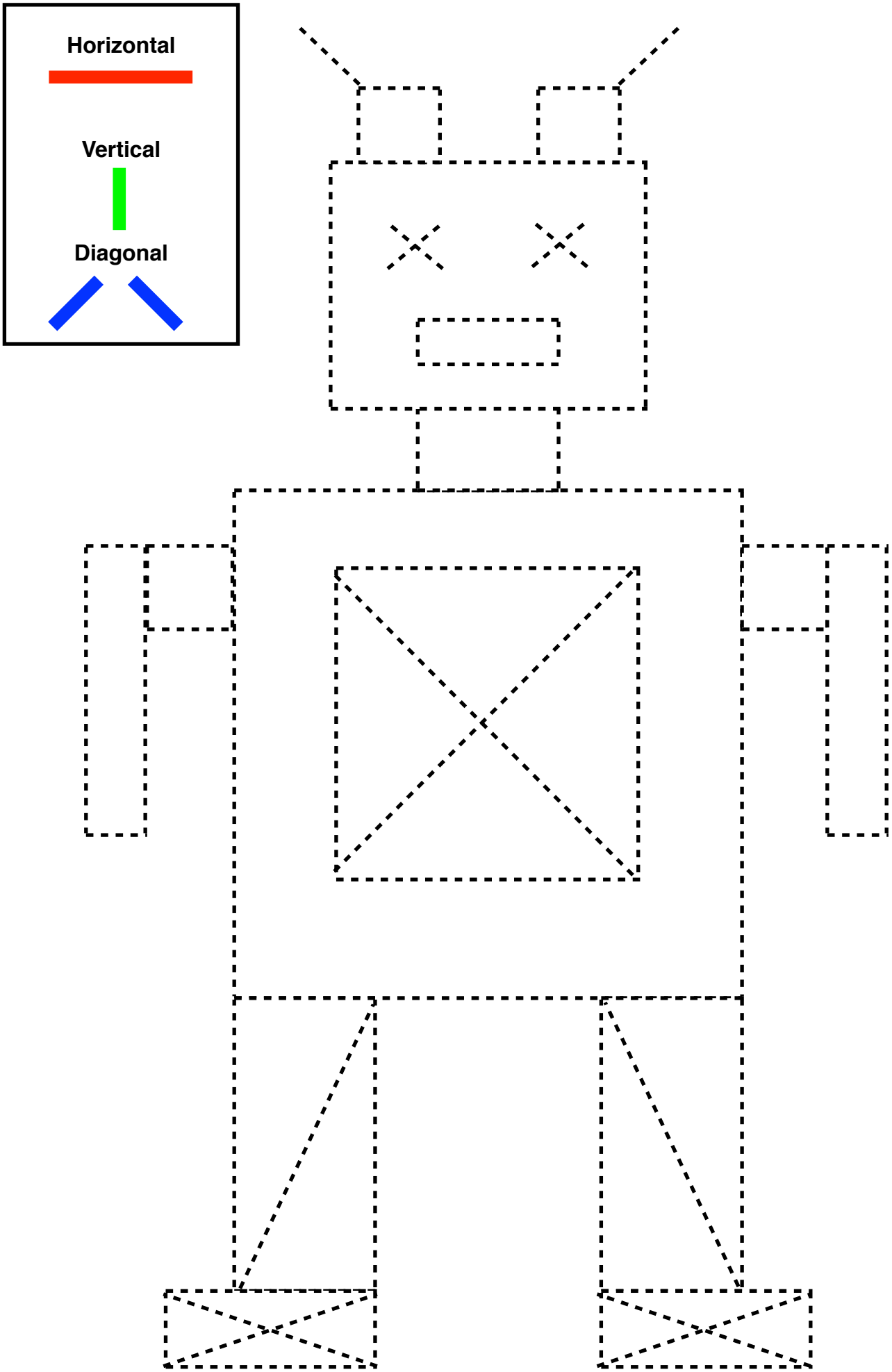

I can sort words with "ow" and "ou."

| ou | ow |
|---|---|
| | |

| | | | | |
|---|---|---|---|---|
| plow | round | about | out | now |
| cloud | chow | cow | how | pouch |

By Rachel Nielson

© Teaching Ideas www.teachingideas.co.uk

Place value matching - Cut out the numbers and glue them in the correct boxes.

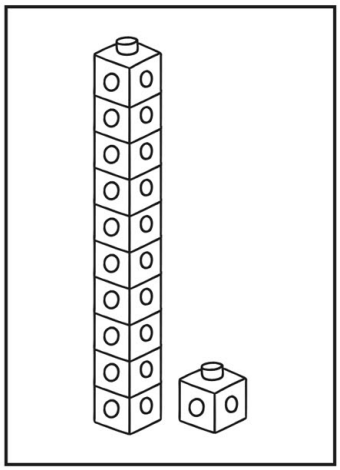

=

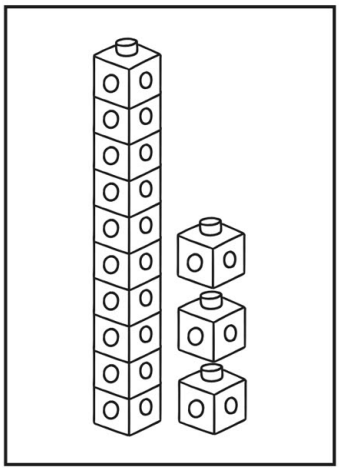

=

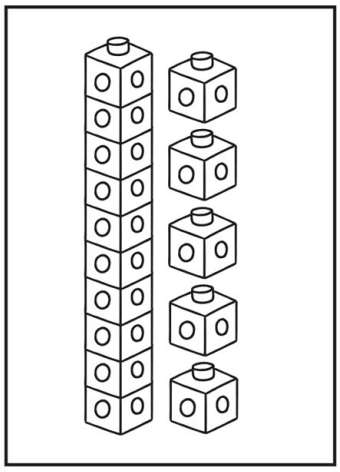

=

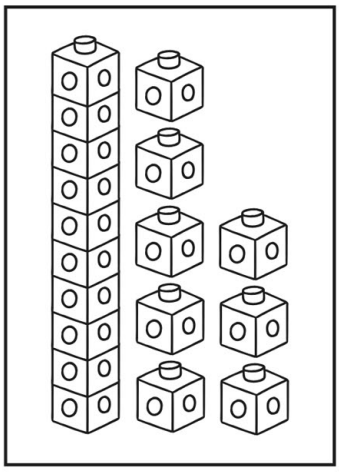

=

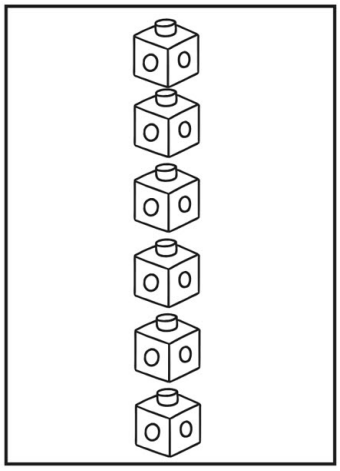

=

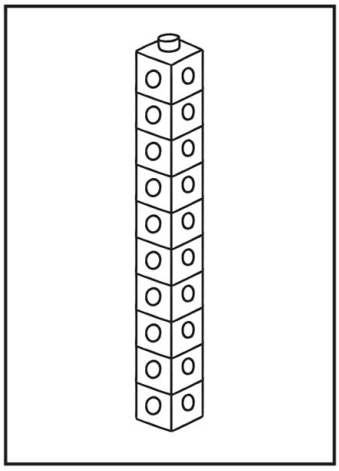

=

| | | | | | |
|---|---|---|---|---|---|
| 11 | 10 | 6 | 13 | 18 | 15 |

# How Many Tens and Ones?

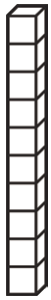
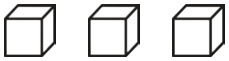

| tens | ones |
|---|---|
| | |

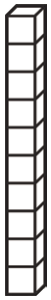
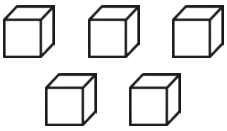

| tens | ones |
|---|---|
| | |

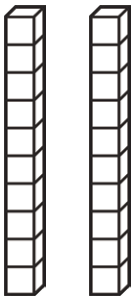
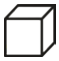

| tens | ones |
|---|---|
| | |

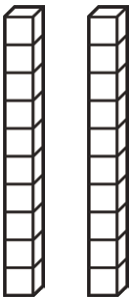
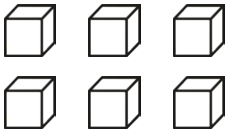

| tens | ones |
|---|---|
| | |

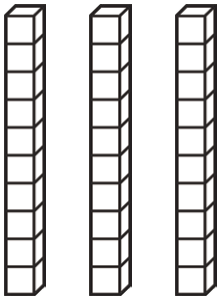
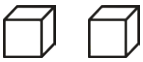

| tens | ones |
|---|---|
| | |

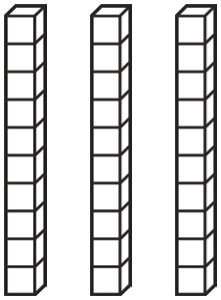
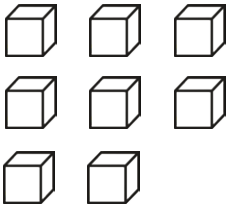

| tens | ones |
|---|---|
| | |



visit twinkl.com

# Place Value

| Number | Words | Expanded Form | Picture |
|---|---|---|---|
| | ____tens<br>____ones | 50 + 2 =___ | |
| | 3 tens<br>9 ones | ___+___=___ | |
| | ____tens<br>____ones | 20 + 7=___ | |
| | ____tens<br>____ones | ___+___=___ | 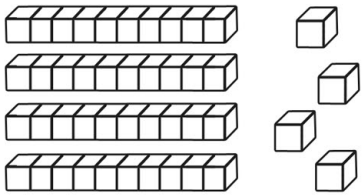 |
| 75 | ____tens<br>____ones | ___+___=___ | |
| 15 | ____tens<br>____ones | ___+___=___ | |
| | ____tens<br>____ones | 70 + 8=___ | |

# OW & OU Word Sort

Directions: Read the words in the boxes. Sort the words.

| | | | |
|---|---|---|---|
| pouch | now | found | chow |
| out | about | plow | round |
| how | cow | cloud | flower |

| ow | ou |
|---|---|
| | |
| | |
| | |
| | |
| | |
| | |
| | |
| | |
| | |
| | |
| | |
| | |
| | |
| | |
| | |

By Rachel Nielson

# Find and Write the 'ou' Words

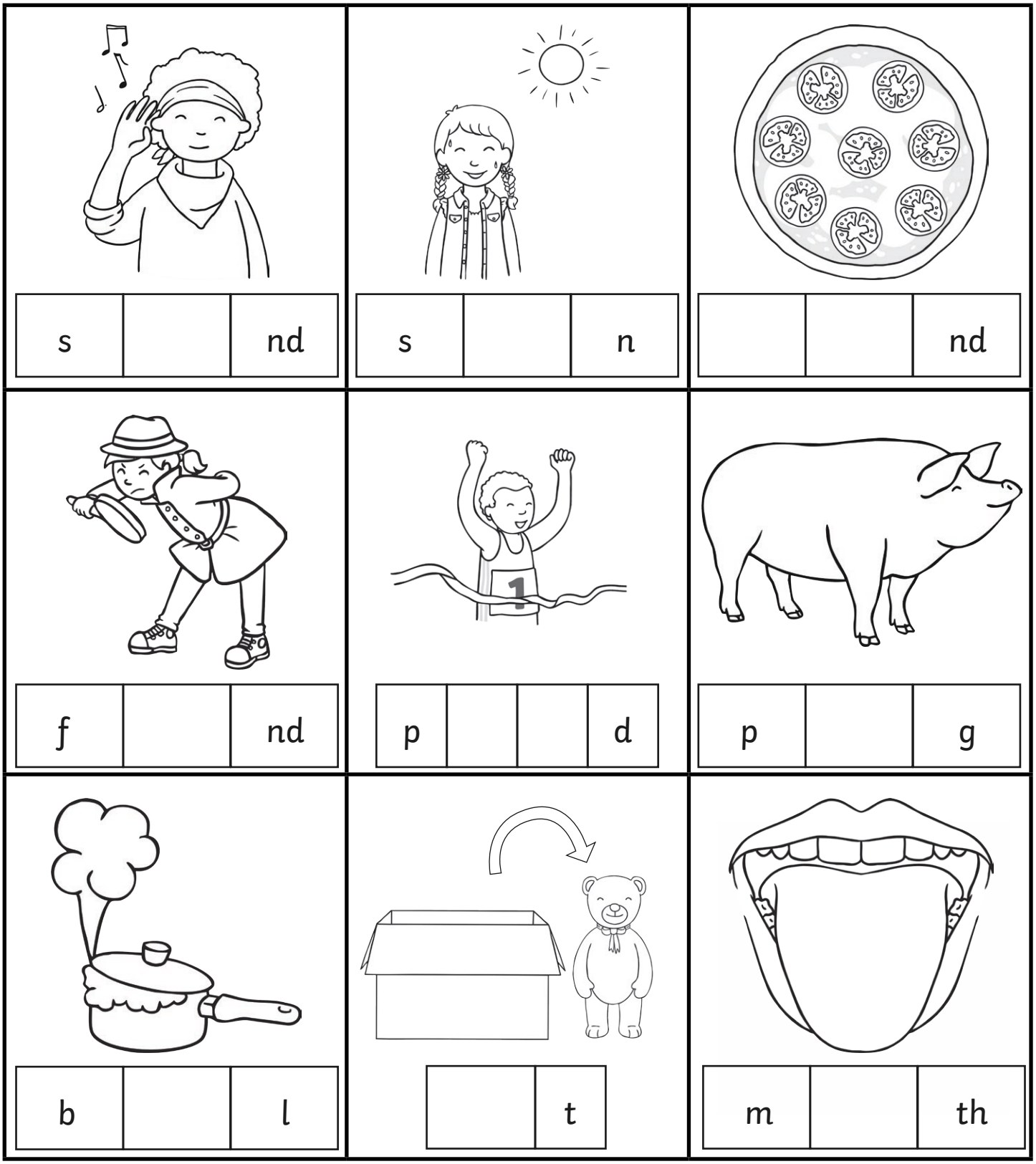

Write the words and then colour the pictures with an 'ou' sound in them.

twinkl.co.uk

Name _____

# Hundreds, Tens, and Ones

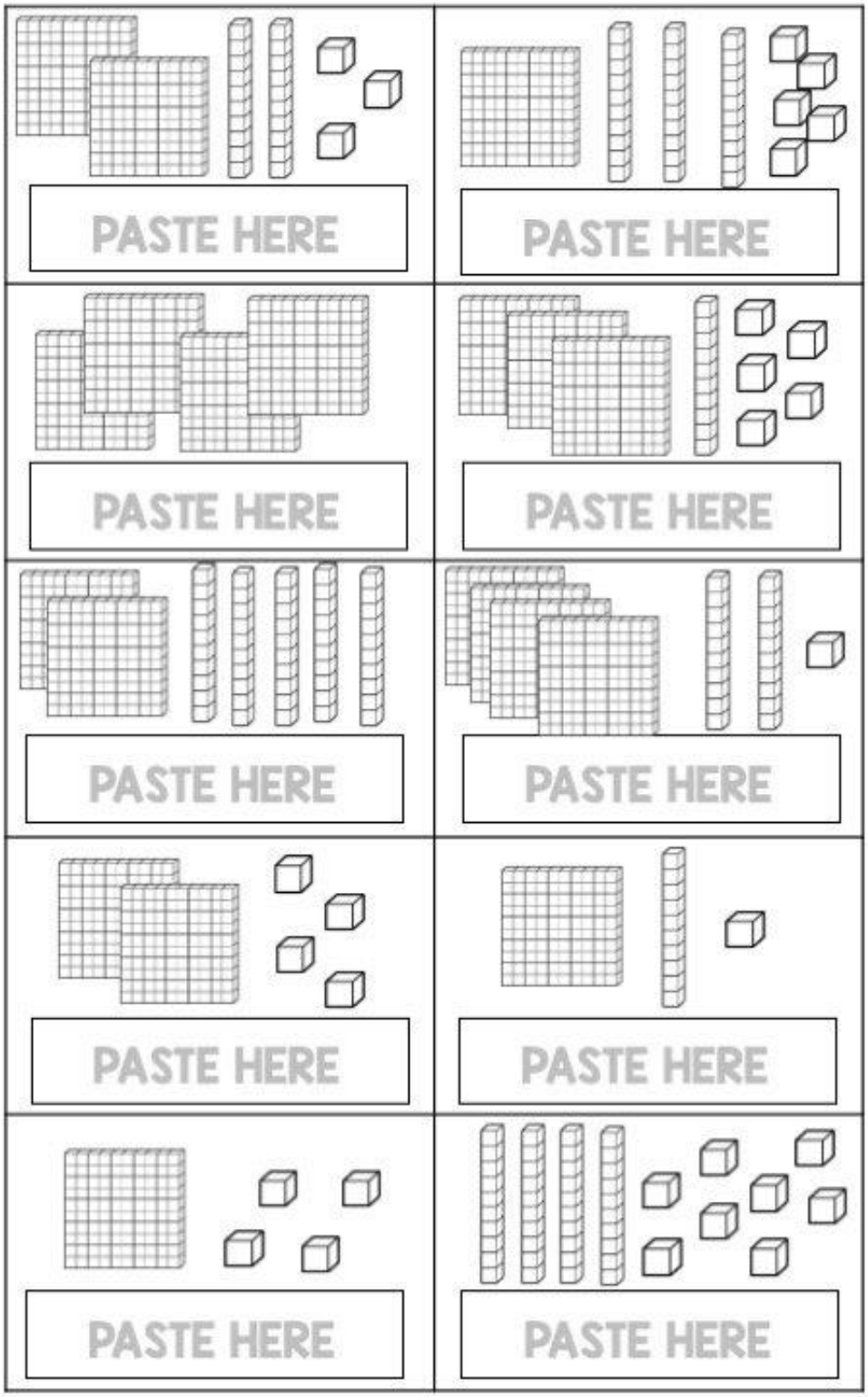

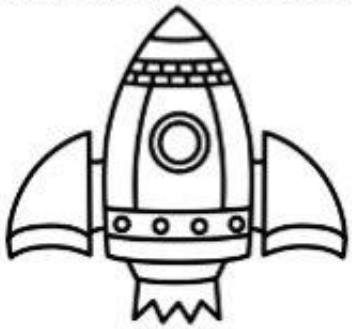

Directions: Cut and paste the value to match the base ten blocks.

315

48

111

223

250

135

104

400

421

204

©Lucky Little Learners 2020

# Place Value to 3 Digits

| Number | Words | Expanded Form | Picture |
|---|---|---|---|
| _____ | ____ hundreds<br>____ tens<br>____ ones | 500 + 40 + 1<br>= _____ | |
| _____ | 2 hundreds<br>6 tens<br>1 ones | _____ + _____ + ___<br>= _____ | |
| 824 | ____ hundreds<br>____ tens<br>____ ones | _____ + _____ + ___<br>= _____ | |
| _____ | ____ hundreds<br>____ tens<br>____ ones | _____ + _____ + ___<br>= _____ | 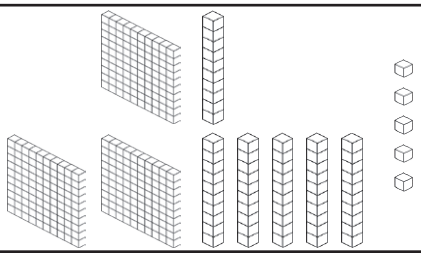 |
| 156 | ____ hundreds<br>____ tens<br>____ ones | _____ + _____ + ___<br>= _____ | |
| _____ | ____ hundreds<br>____ tens<br>____ ones | 300 + 70 + 7<br>= _____ | |
| _____ | 8 hundreds<br>9 tens<br>3 ones | _____ + _____ + ___<br>= _____ | |

Name: _____ Date: _____

# Volume and Capacity

Colour the item that holds less.

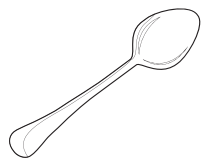

spoon

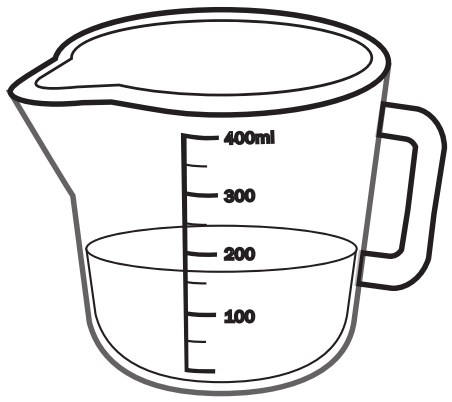


jug

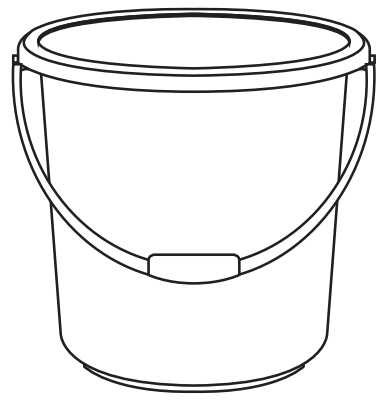

bucket

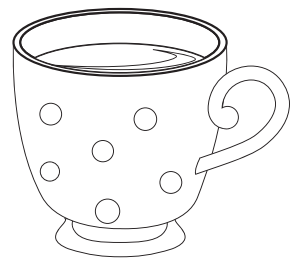

cup

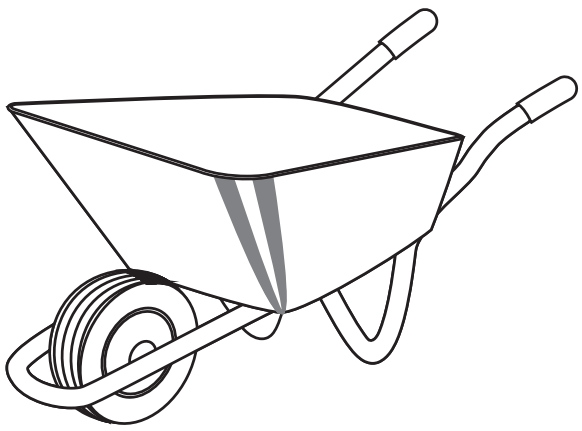

wheelbarrow

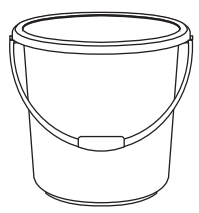

bucket

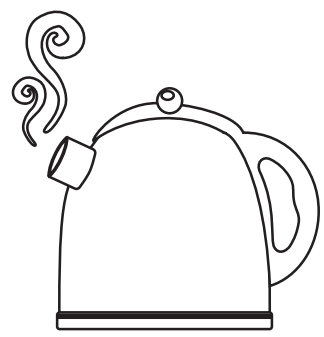

kettle

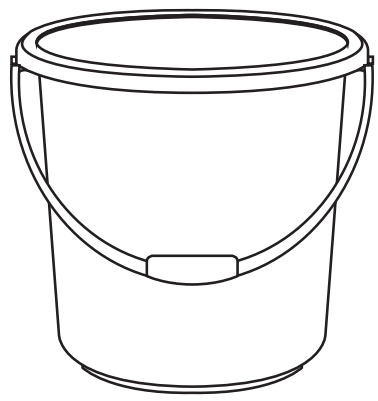

bucket

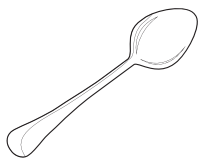

spoon

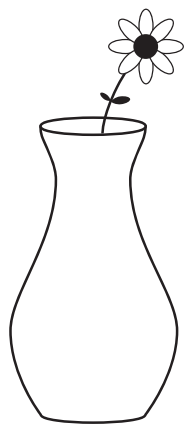

vase

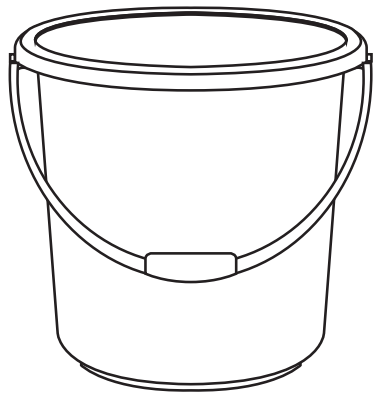

bucket

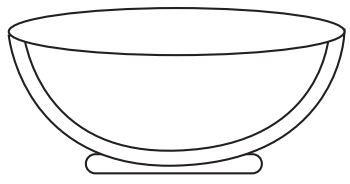

bowl

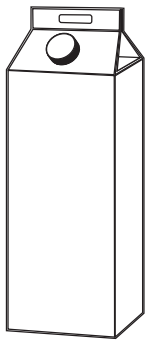

carton

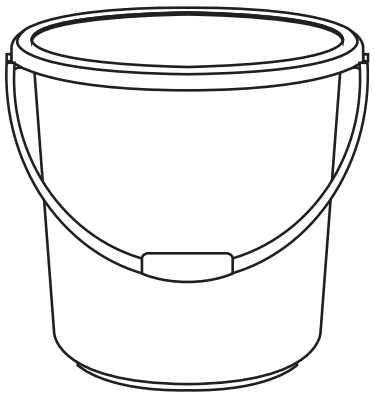

bucket

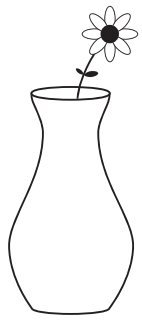

vase

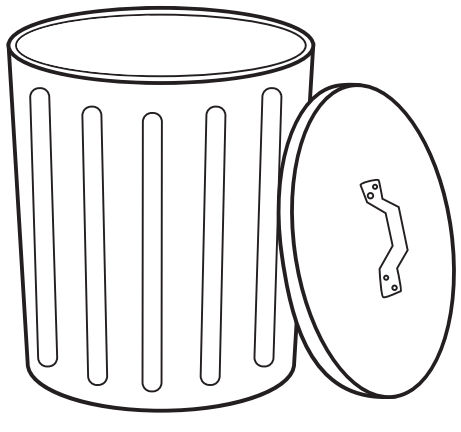

trashcan

TeachStarter.com

Name: _____ Date: _____

# Volume and Capacity

Number the items from smallest to biggest (ascending order).

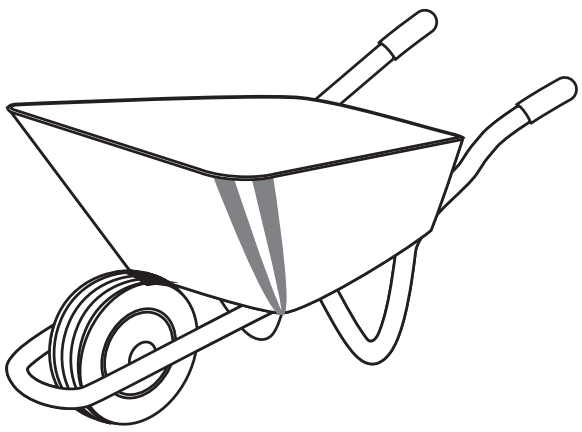
☐ wheelbarrow

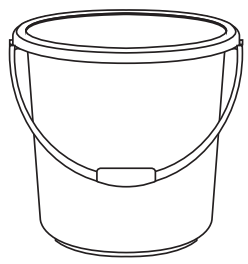
☐ bucket

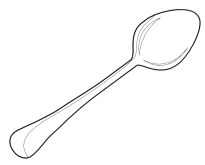
☐ spoon

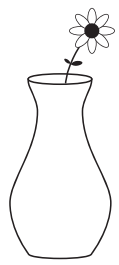
☐ vase

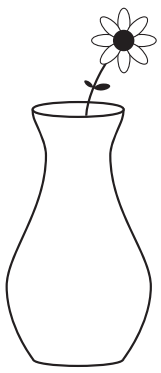
☐ vase

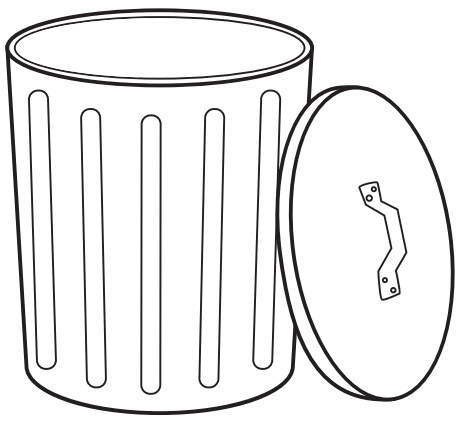
☐ trashcan

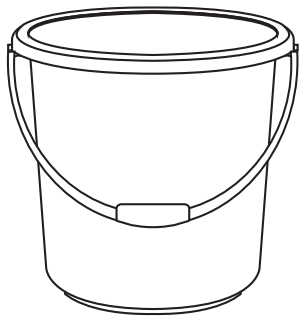
☐ bucket

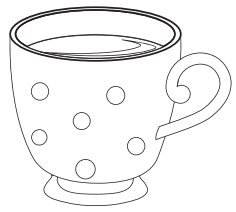
☐ cup

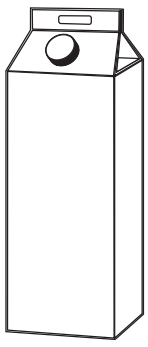
☐ carton

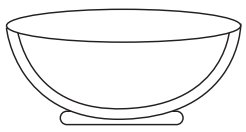
☐ bowl

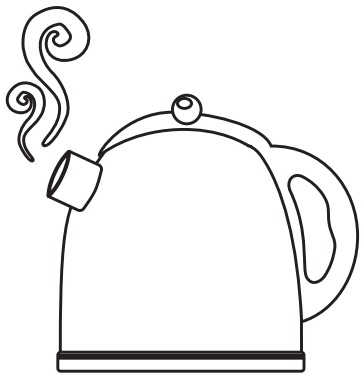
☐ kettle

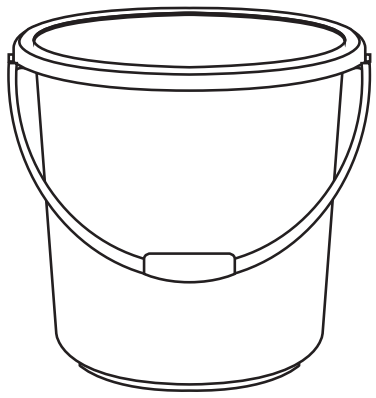
☐ bucket

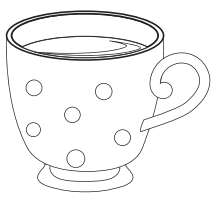
☐ cup

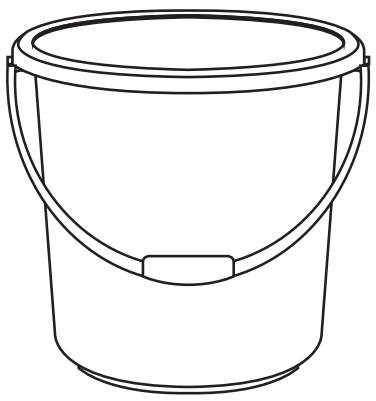
☐ bucket

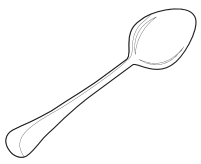
☐ spoon

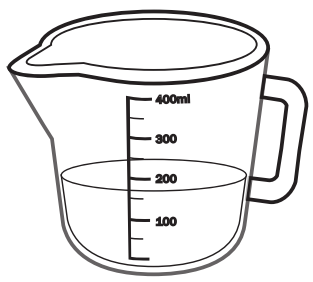

☐ jug

TeachStarter.com

Name: _____ Date: _____

# Volume and Capacity

Colour the item you would use to fill the bucket.

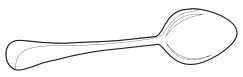

spoon

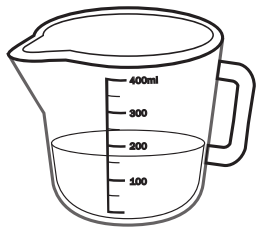


jug

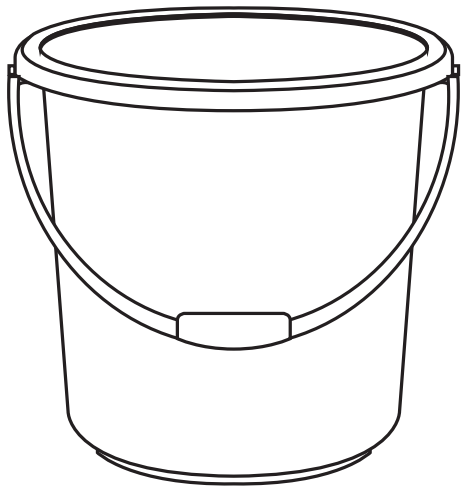

Colour the item you would use to fill the cup.

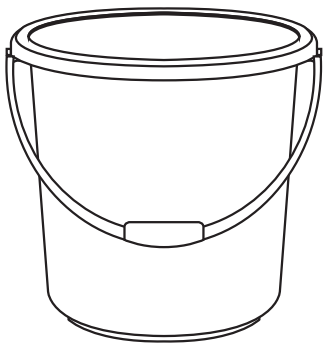

bucket

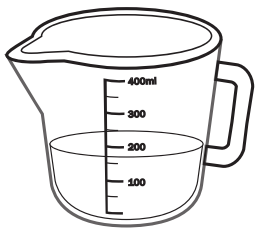


jug

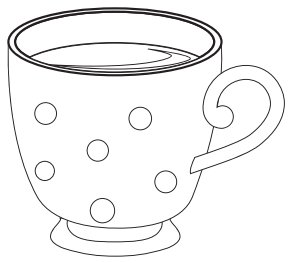

Colour the item you would use to fill the kettle.

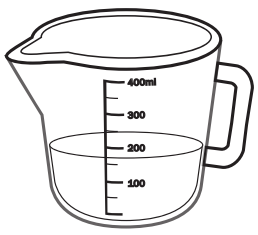


jug

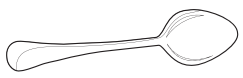

spoon

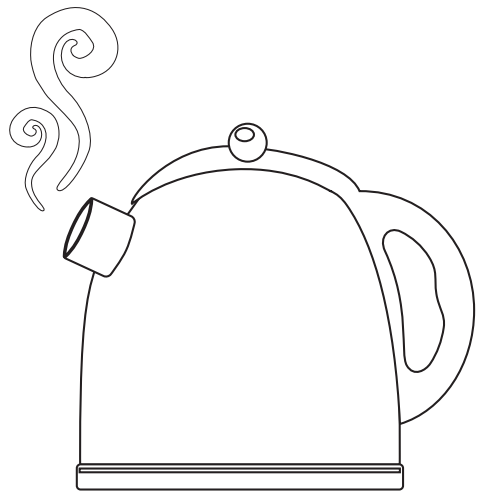

Colour the item you would use to fill the shakers.

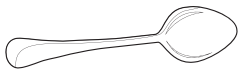

spoon

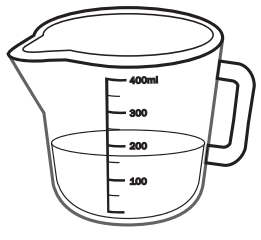


jug

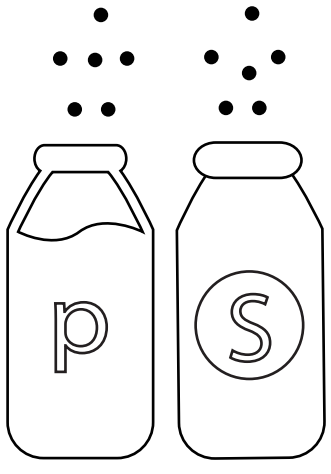


TeachStarter.com

Name: _____ Date: _____

# Volume and Capacity

Colour the item you would use to fill the wheelbarrow.

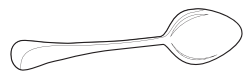

spoon

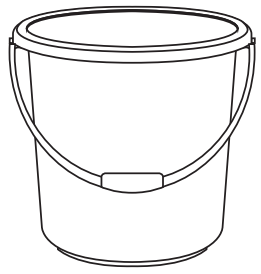

bucket

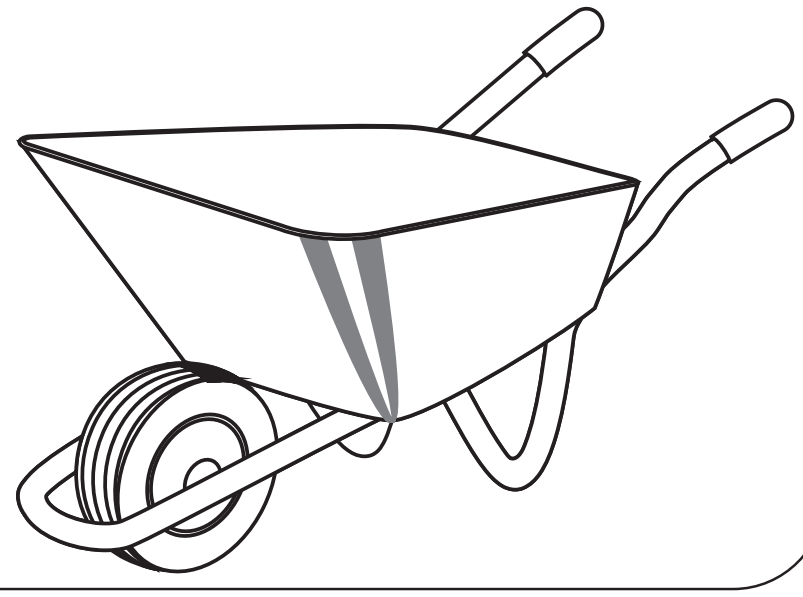

Colour the item you would use to fill the vase.

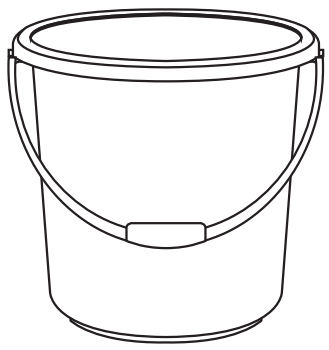

bucket

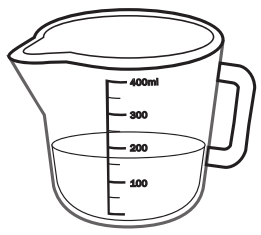


jug

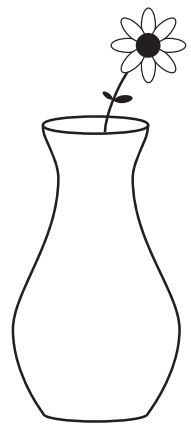

Colour the item you would use to fill the bucket.

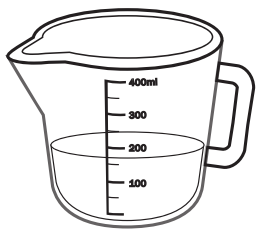


jug

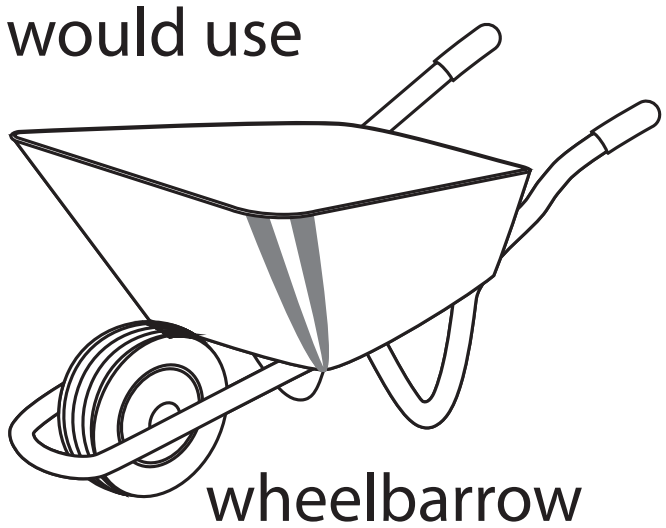

wheelbarrow

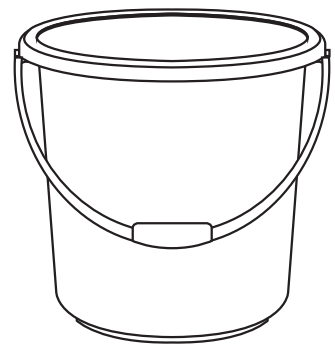

Colour the item you would use to fill the bowl.

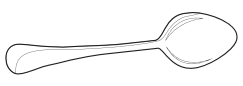

spoon

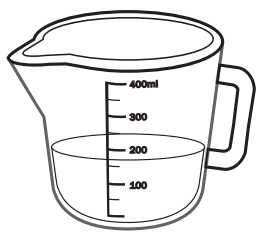


jug

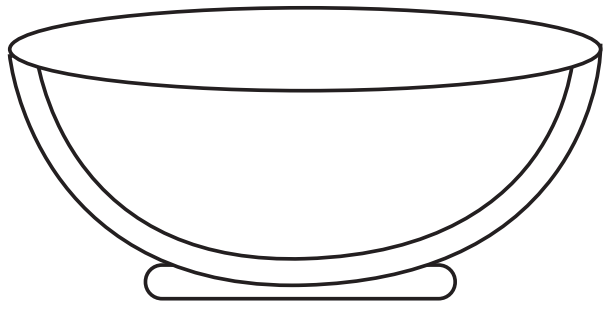

TeachStarter.com

Name: _____ Date: _____

# Volume and Capacity

Colour the item that holds less.

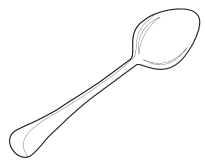

spoon

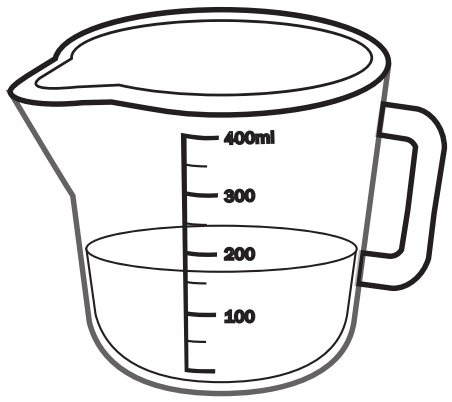


jug

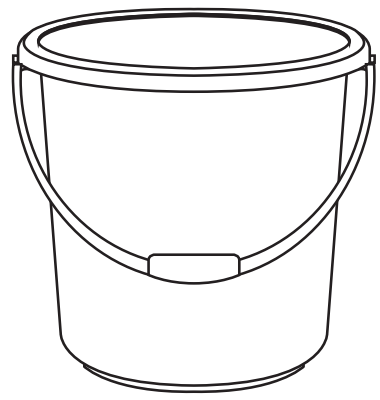

bucket

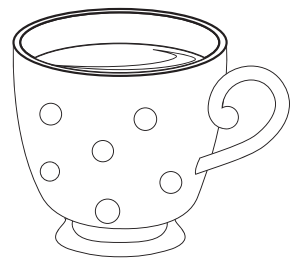

cup

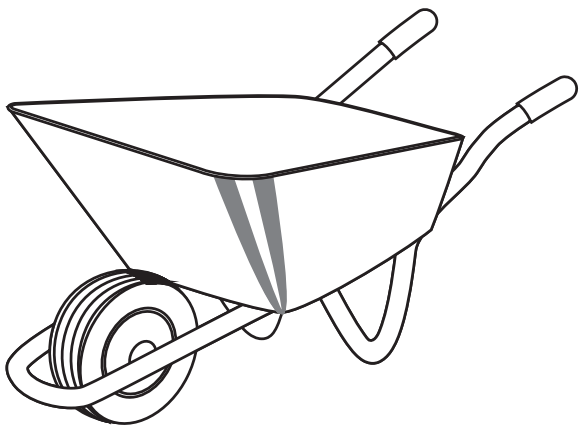

wheelbarrow

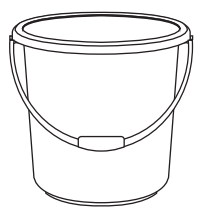

bucket

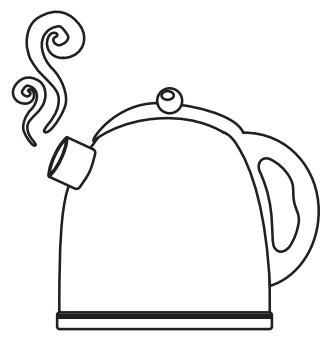

kettle

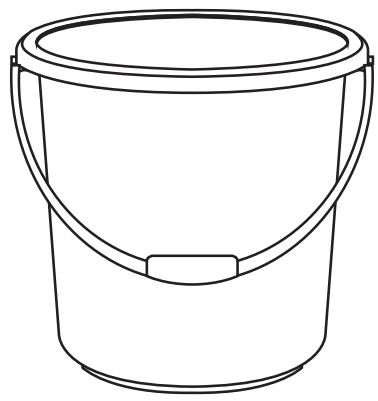

bucket

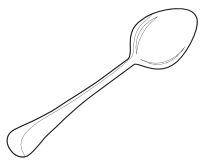

spoon

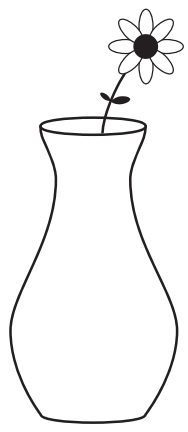

vase

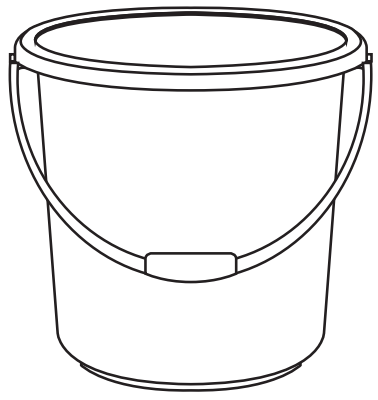

bucket

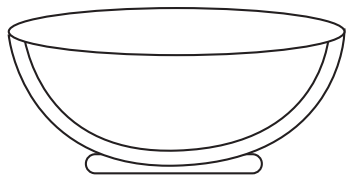

bowl

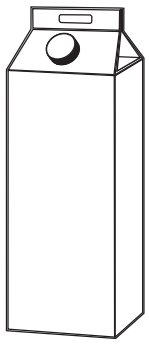

carton

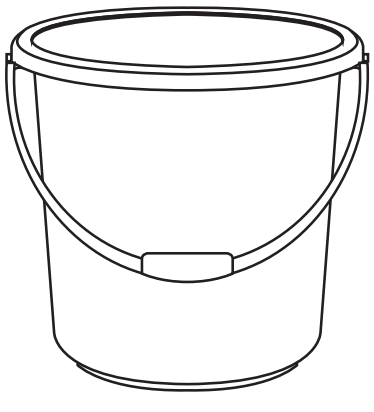

bucket

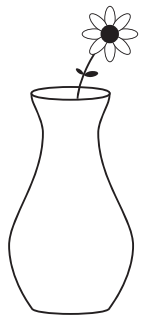

vase

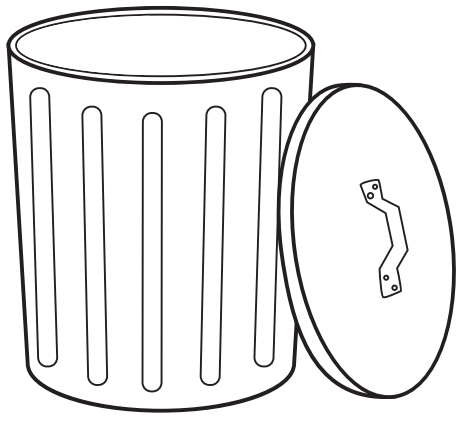

trashcan

TeachStarter.com

Name: _____ Date: _____

# Volume and Capacity

Colour the item that holds more.

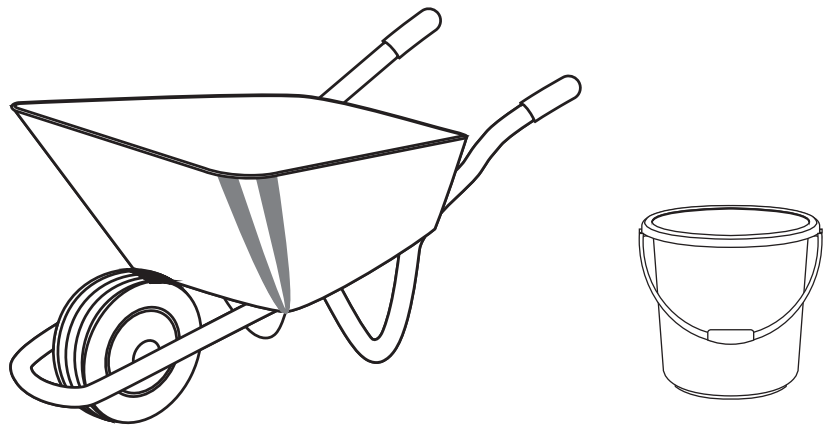

wheelbarrow bucket

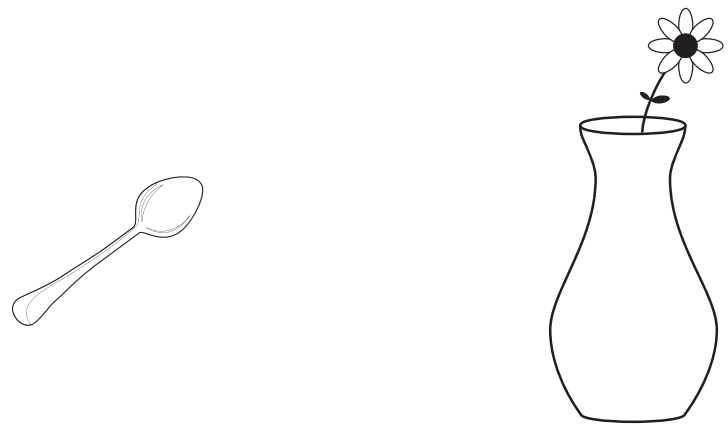

spoon vase

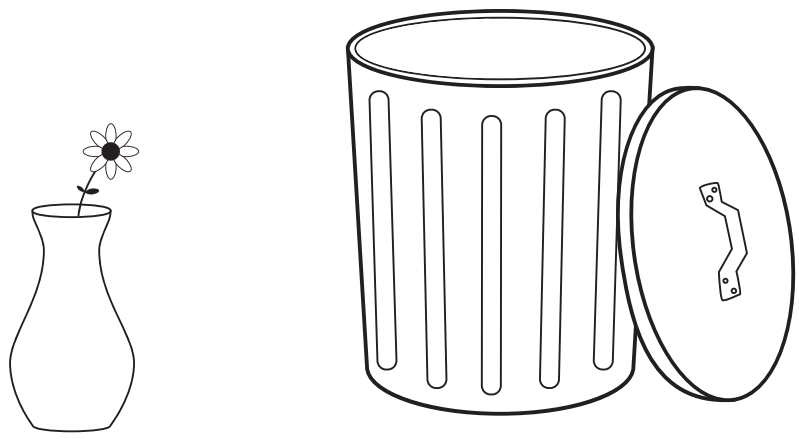

vase trashcan

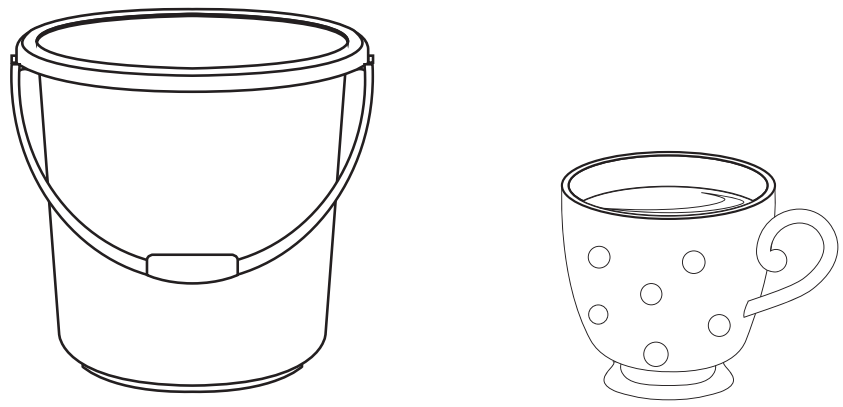

bucket cup

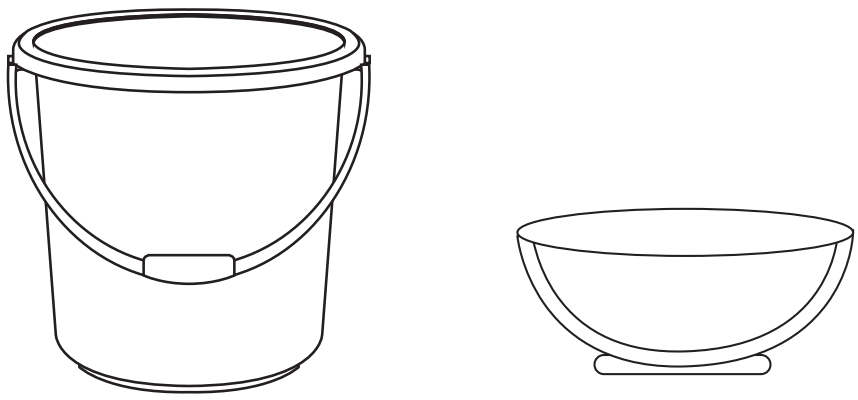

bucket bowl

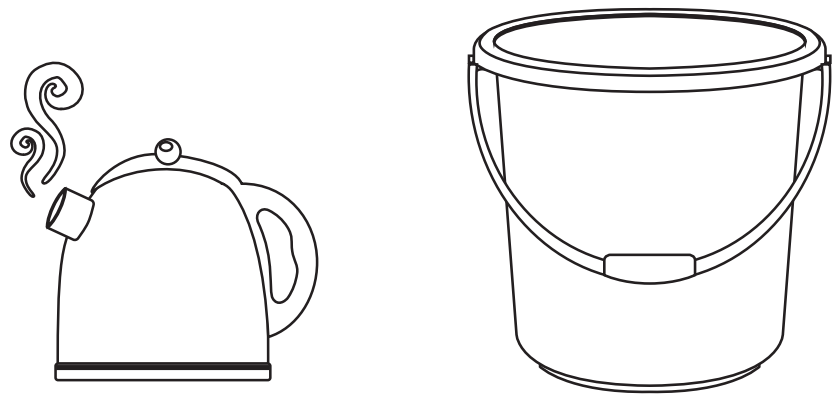

kettle bucket

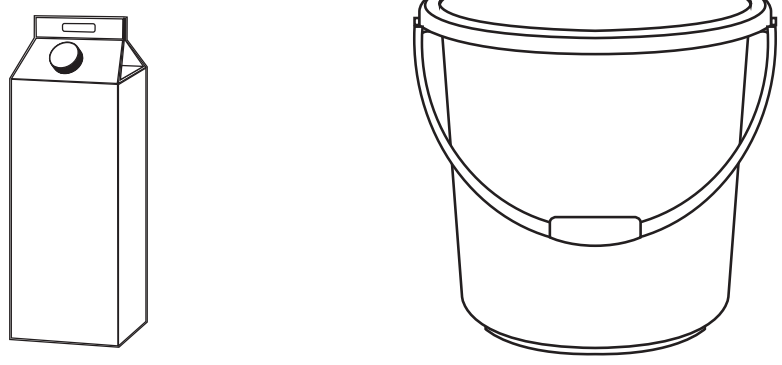

carton bucket

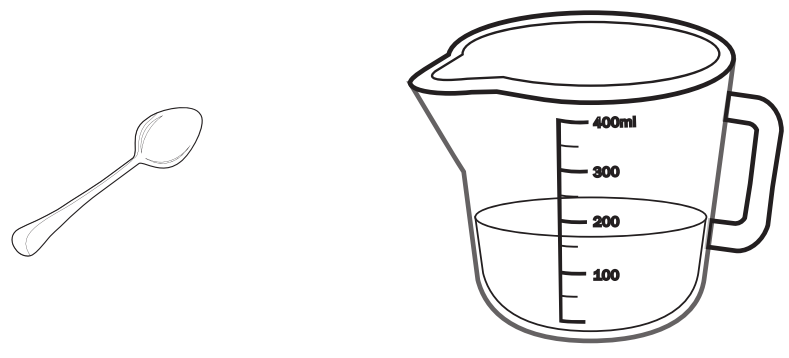


spoon jug

TeachStarter.com

Name: _____ Date: _____

# Volume and Capacity

Number the items from smallest to biggest (ascending order).

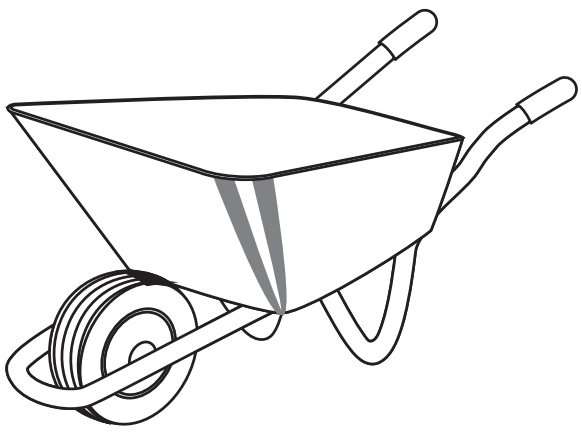
☐ wheelbarrow

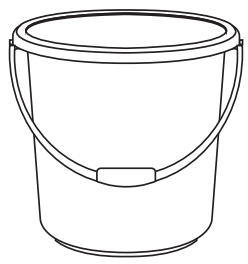
☐ bucket

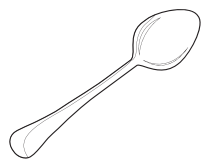
☐ spoon

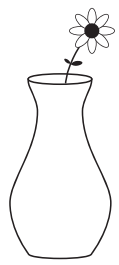
☐ vase

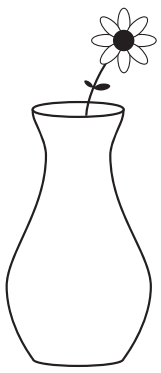
☐ vase

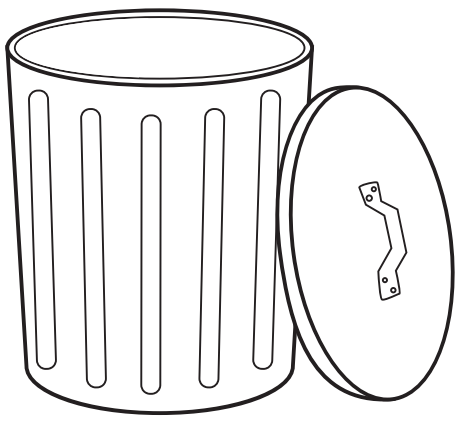
☐ trashcan

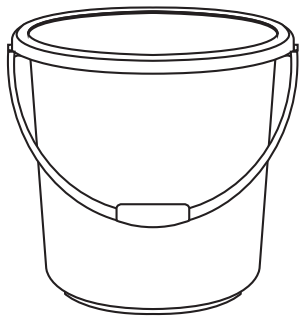
☐ bucket

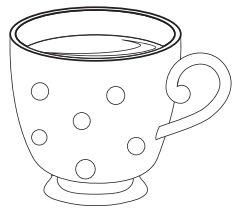
☐ cup

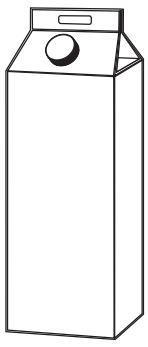
☐ carton

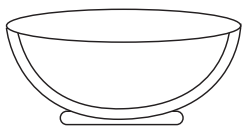
☐ bowl

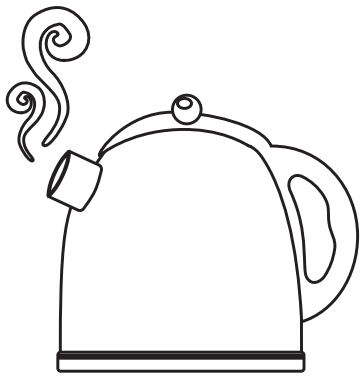
☐ kettle

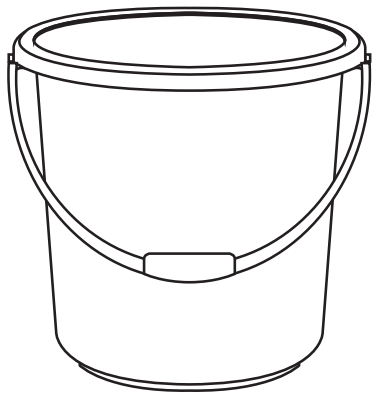
☐ bucket

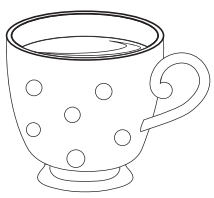
☐ cup

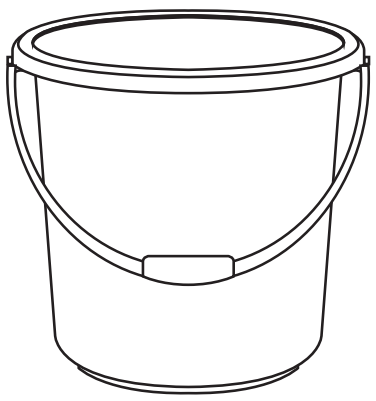
☐ bucket

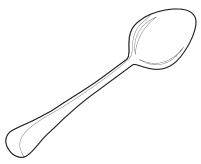
☐ spoon

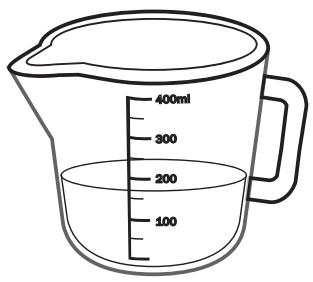

☐ jug

TeachStarter.com

Name: _____ Date: _____

# Volume and Capacity

Number the items from smallest to biggest (ascending order).

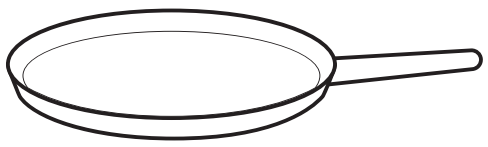
☐ frypan

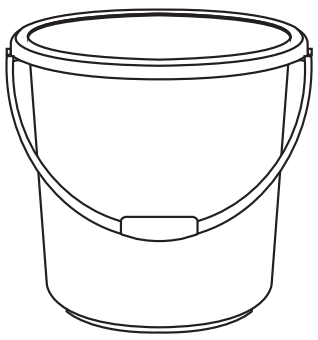
☐ bucket

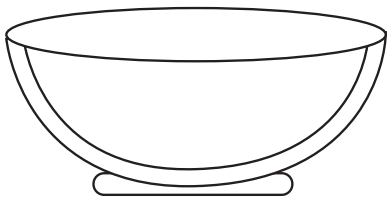
☐ bowl

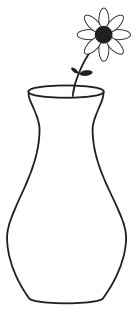
☐ vase

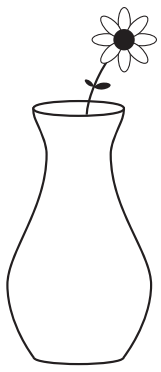
☐ vase

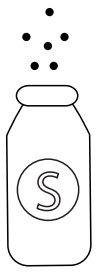

☐ salt shaker

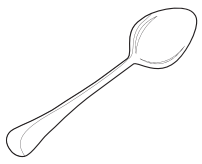
☐ spoon

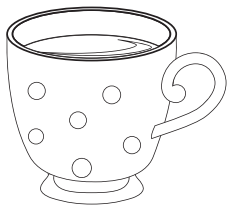
☐ cup

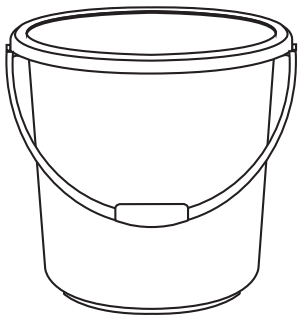
☐ bucket

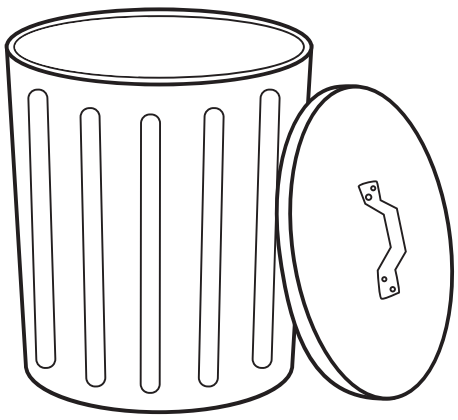
☐ trashcan

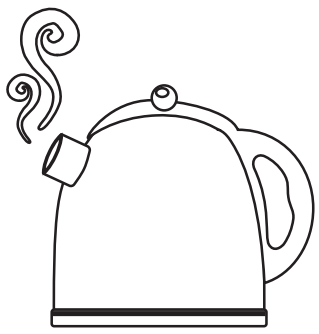
☐ kettle

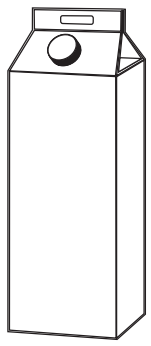
☐ carton

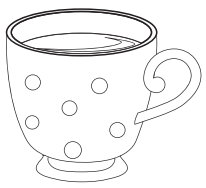
☐ cup

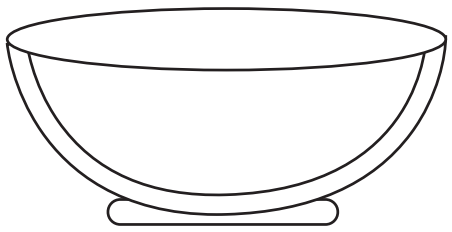
☐ bowl

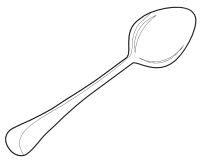
☐ spoon

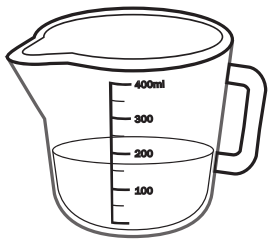

☐ jug

TeachStarter.com

Thursday 2nd September, 2021

d e d e d e d e d e

D E D E D E D E

Mr Day excitedly dipped his

delicious dunkeroo's into chocolate.